Chapter 2: Map Activity

A. ***River Valley Civilizations*, p. 30**

1. Identify the modern country in which you would find the following rivers

Nile: _____

Tigris/Euphrates: _____

Indus: _____

Huang He: _____

2.

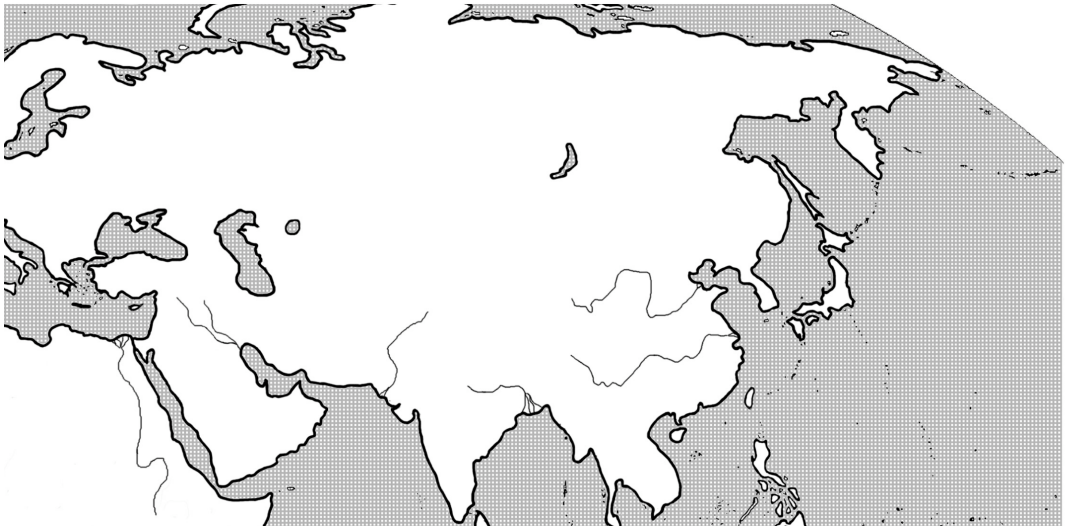

Identify three river valleys that were connected through trade and one that was not. Sketch and label the river-valley civilizations and their trading contacts.

Connected through trade:_____

Not connected through trade: _____

3. Identify in what order these river valleys emerged.

1. _____

2. _____

3. _____

4. _____

B. ***Mesopotamia, p. 31***

1. List the four cities of Sumer.

a. _____ c. _____

b. _____ d. _____

2. According to the map, what has happened to the river courses over time?

3. Southern Mesopotamia is an alluvial plain. "Plain" indicates that it is flat. What does "alluvial" indicate?

3. *Egypt, p. 41*

1. Sketch and shade:
a. Identify and shade Lower and Upper Egypt, and Lower and Upper Nubia.

b. Sketch in Nile River and the delta

c. Label Memphis and Thebes

d.. Shade the rule of the Old, Middle, and New Kingdoms of Egypt and identify the regions conquered (when applicable)

e. Locate and label: Syria, Palestine, Red Sea, and Sinai.

2.

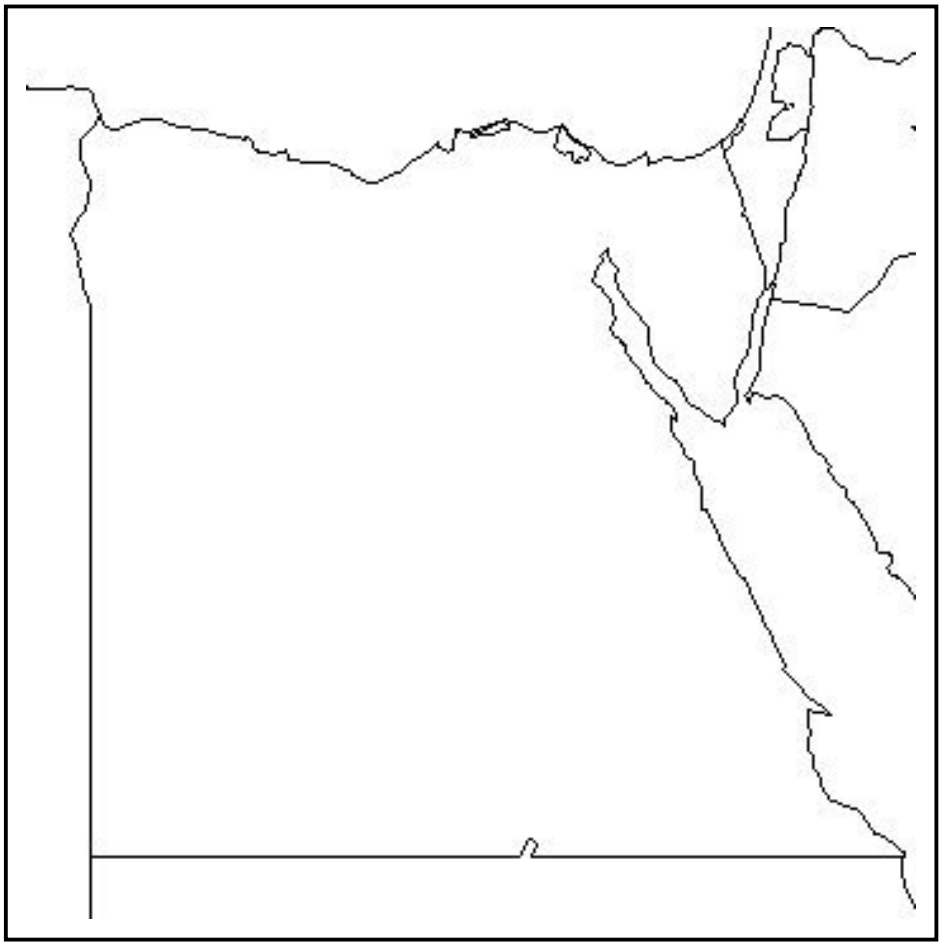

What geographic features define the following:

Lower Egypt:

_____

Upper Egypt:

_____

3. Locate and identify the resources available in the desert regions surrounding the Nile. Sketch them on the map.